Can you match the written time to the digital time?

Three o'clock

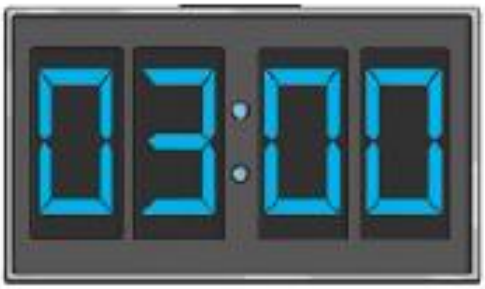

Or

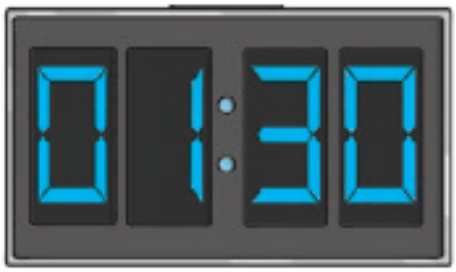

Eleven o'clock

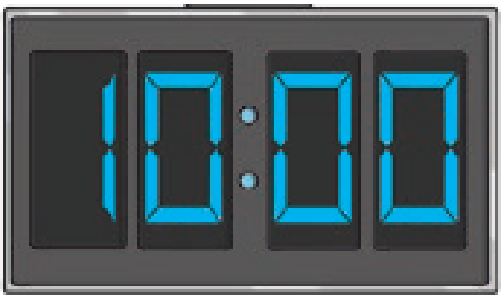

Or

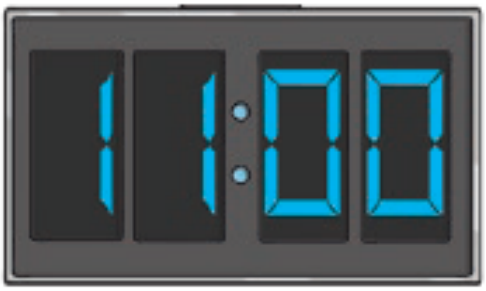

Half past two

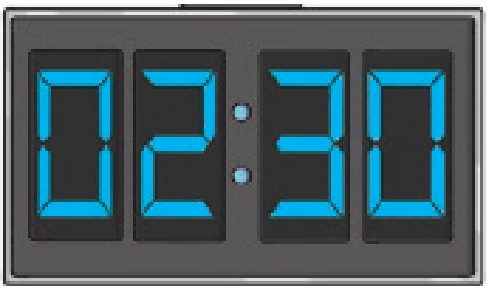

or

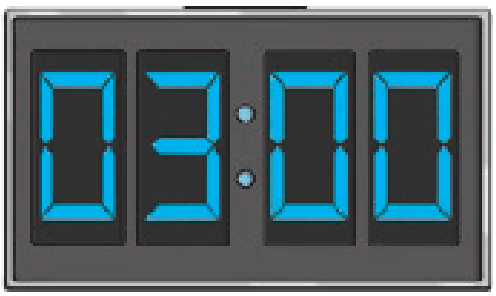

Which clock is right?

Half past eight

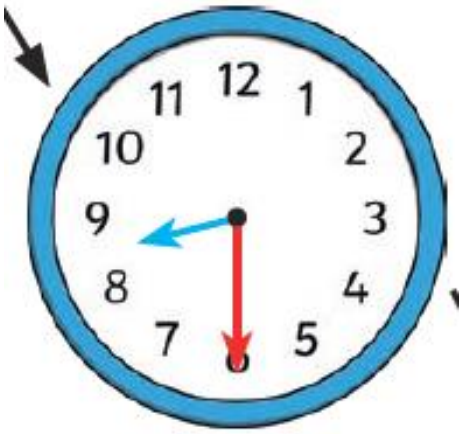

or

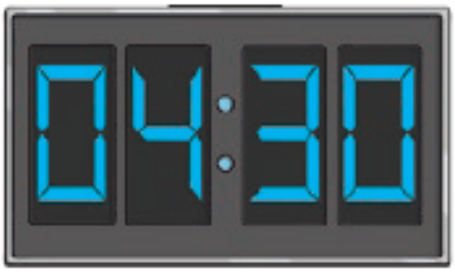

Half past one

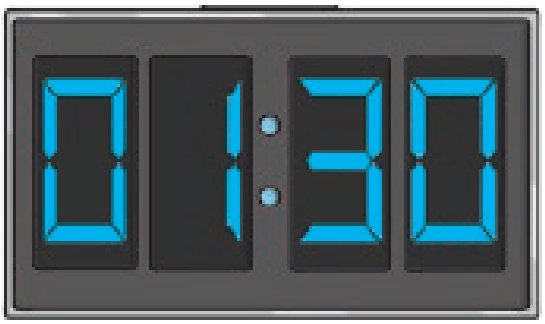

Or

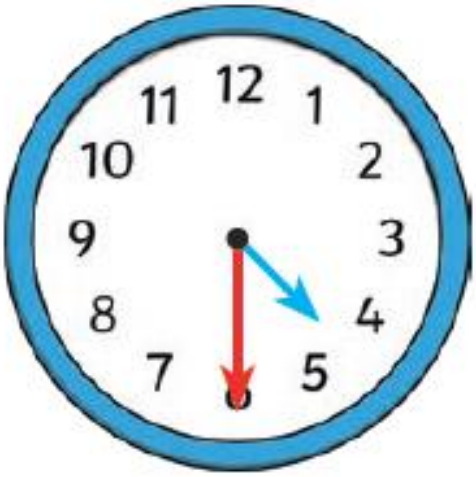